Les doubles

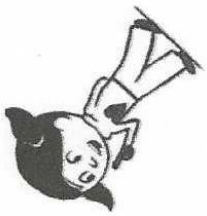	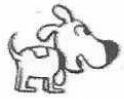 9 + 9 = ?	6 +6 = ? 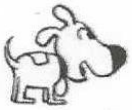	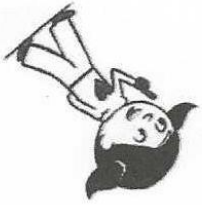
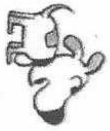 3 + 3 = ?	18 6	12 8	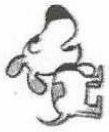 4 + 4 = ?
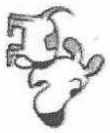 10 + 10 = ?	20 16	10 14	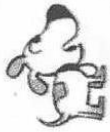 7 + 7 = ?
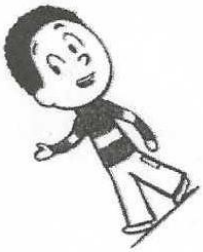	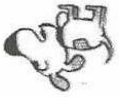 8 + 8 = ?	5 + 5 = ? 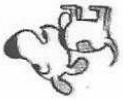	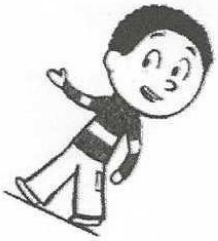